注意：

允許學生個人、非營利性的圖書館或公立學校合理使用本基金會網站所提供之各項試題及其解答。**可直接下載而不須申請**。

重版、系統地複製或大量重製這些資料的任何部分，必須獲得財團法人臺北市九章數學教育基金會的授權許可。

申請此項授權請電郵 ccmp@seed.net.tw

Notice:

Individual students, nonprofit libraries, or schools are permitted to make fair use of the papers and its solutions. Republication, systematic copying, or multiple reproduction of any part of this material is permitted only under license from the Chiuchang Mathematics Foundation.

Requests for such permission should be made by e-mailing Mr. Wen-Hsien SUN ccmp@seed.net.tw

Asia Inter-Cities Teenager's Mathematics Olympiad
Bogor, West Java, INDONESIA

Team Contest

Time limit: 60 minutes 2013/12/28

Instructions:

- Do not turn to the first page until you are told to do so.
- Remember to write down your team name in the space indicated on every page.
- There are 10 problems in the Team Contest, arranged in increasing order of difficulty. Each question is printed on a separate sheet of paper. Each problem is worth 40 points and complete solutions of problem 2, 4, 6, 8 and 10 are required for full credits. Partial credits may be awarded. In case the spaces provided in each problem are not enough, you may continue your work at the back page of the paper. Only answers are required for problem number 1, 3, 5, 7 and 9.

  The four team members are allowed 10 minutes to discuss and distribute the first 8 problems among themselves. Each student must attempt at least one problem. Each will then have 35 minutes to write the solutions of their allotted problem independently with no further discussion or exchange of problems. The four team members are allowed 15 minutes to solve the last 2 problems together.
- Diagrams are NOT drawn to scale. They are intended only as aids.
- No calculator or calculating device or electronic devices are allowed.
- Answer must be in pencil or in blue or black ball point pen.
- All papers shall be collected at the end of this test.

Team Name : _____

----- Jury use only ---

Problem 1 Score	Problem 2 Score	Problem 3 Score	Problem 4 Score	Problem 5 Score	Total Score
Problem 6 Score	Problem 7 Score	Problem 8 Score	Problem 9 Score	Problem 10 Score	

TEAM CONTEST

Team : _____ *Score* : _____

1. The diagram below shows a piece of 5×5 paper with four holes. Show how to cut it into rectangles, with as few of them being unit squares as possible.

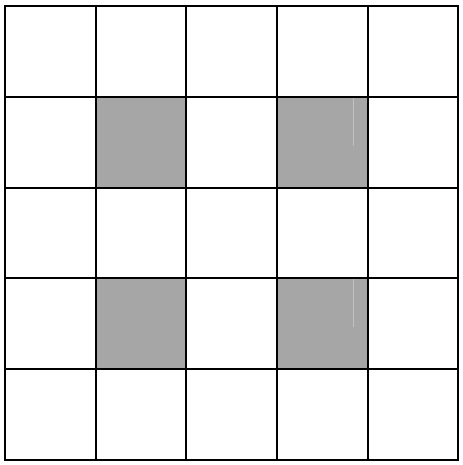

ANSWER:

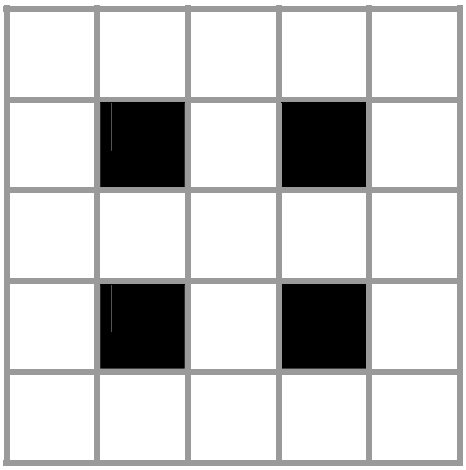

TEAM CONTEST

Team : _____ *Score* : _____

2. Let $p = 6 - \sqrt{35}$ and $q = 6 + \sqrt{35}$. Define $M_n = p^n + q^n$. Determine the last two digits of $M_0 + M_1 + M_2 + ... + M_{2013}$.

ANSWER: _____

TEAM CONTEST

Team : _____ *Score* : _____

3.

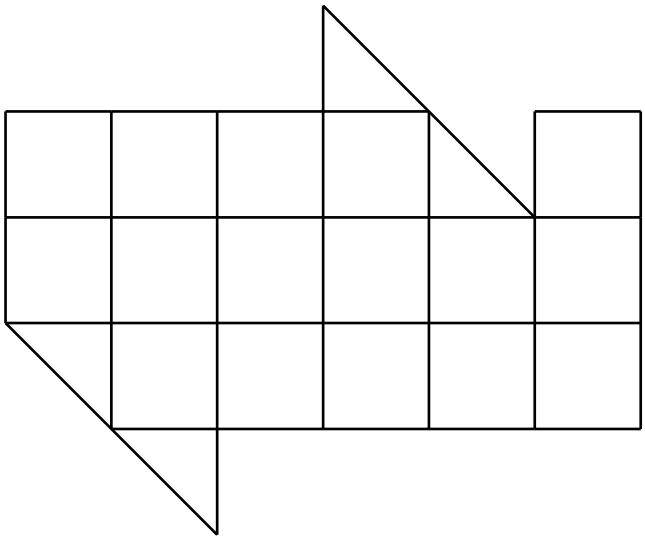

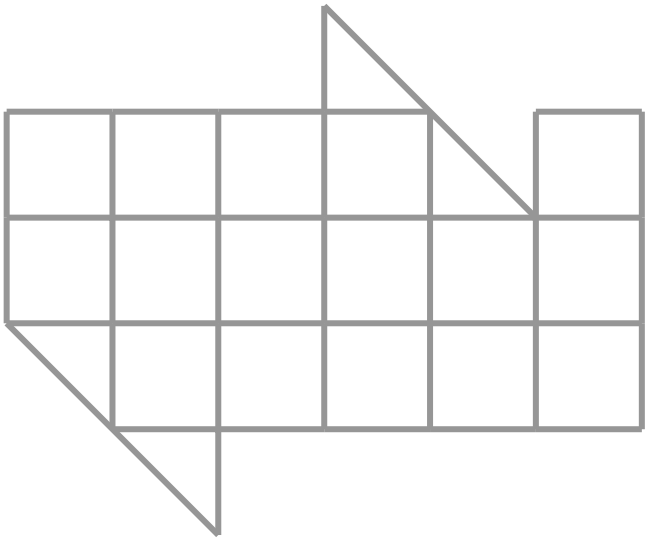

Dissect the figure in the diagram below into two congruent pieces, which may be rotated or reflected.

ANSWER: _____

TEAM CONTEST

Team : _____ *Score* : _____

4. If $x^2 - yz - zw - wy = 116$, $y^2 - zw - wx - xz = 117$, $z^2 - wx - xy - yw = 130$ and $w^2 - xy - yz - zx = 134$, find the value of $x^2 + y^2 + z^2 + w^2$.

ANSWER: _____

TEAM CONTEST

Team : _____ *Score* : _____

5.

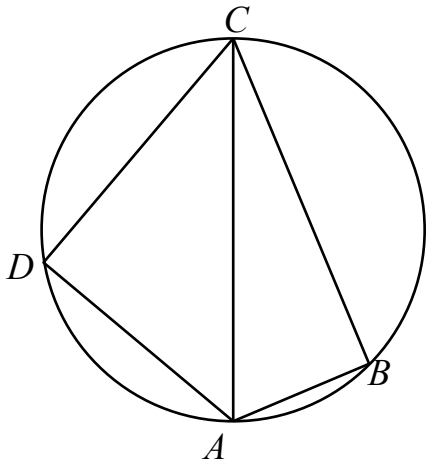

$ABCD$ is a cyclic quadrilateral with diameter AC. The lengths of AB, BC, CD and AC are positive integers in cm. If the length of DA is $\sqrt{99}$ cm, find the maximum value of $AB + BC + CD$, in cm.

ANSWER: _____ cm

TEAM CONTEST

Team : _____ *Score* : _____

6. A bag contains one coin labeled 1, two coins labeled 2, three coins labeled 3, and so on. Finally, there are forty-nine coins labeled 49 and 50 coins labeled 50. Coins are drawn at random from the bag. At least how many coins must be drawn in order to ensure that at least 12 coins of same kind have been picked up?

ANSWER: _____ coins

TEAM CONTEST

Team : _____ *Score* : _____

7.

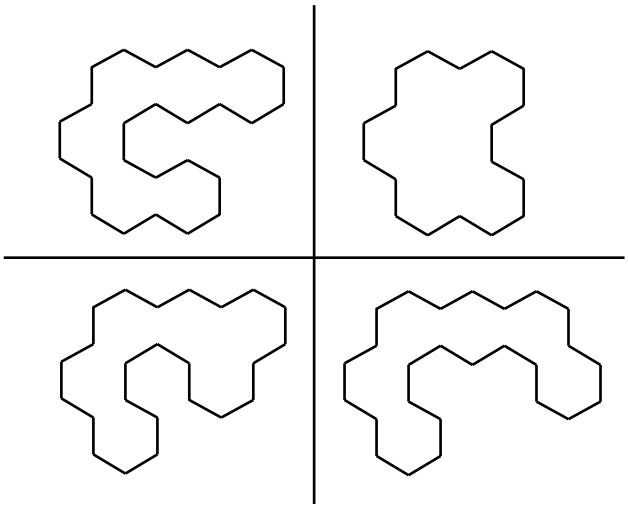

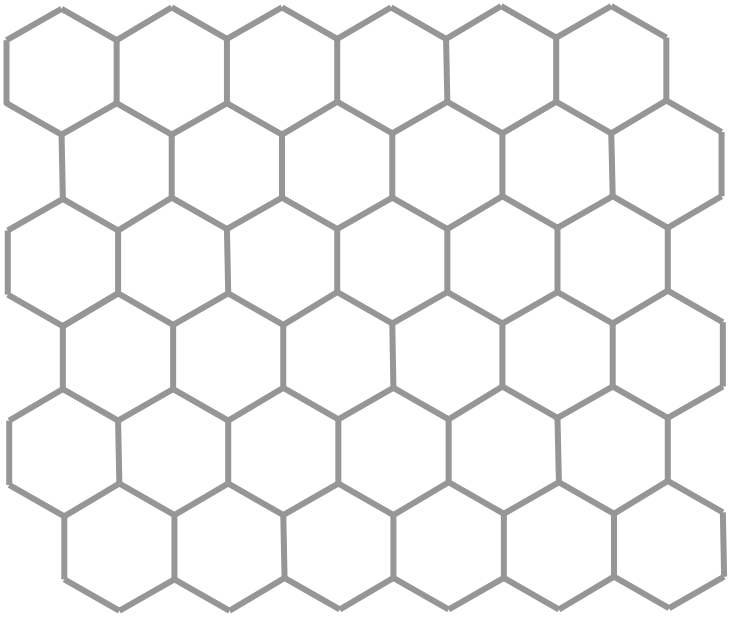

Ordinary 2×2 magic squares do not exist unless the same number is used in all four cells. However, it may be possible in geometric magic squares, though none has yet been found. The diagram below shows an almost magic square. Find a magic constant which can be formed by the two pieces without overlapped in each row, each column and one of the two diagonals. Rotations and reflections of the pieces are allowed.

ANSWER: _____

TEAM CONTEST

Team : _____ *Score* : _____

8.

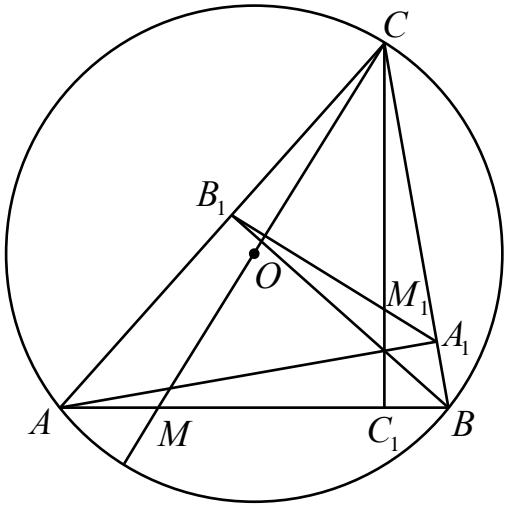

AA_1, BB_1 and CC_1 are the altitudes and point O is the circumcentre (the centre of the circumscribed circle) of $\triangle ABC$. M and M_1 are the points of intersections of CO and AB, and of CC_1 and A_1B_1, respectively.
Prove that $MA \times M_1B_1 = MB \times M_1A_1$.

TEAM CONTEST

Team : _____ *Score* : _____

9.

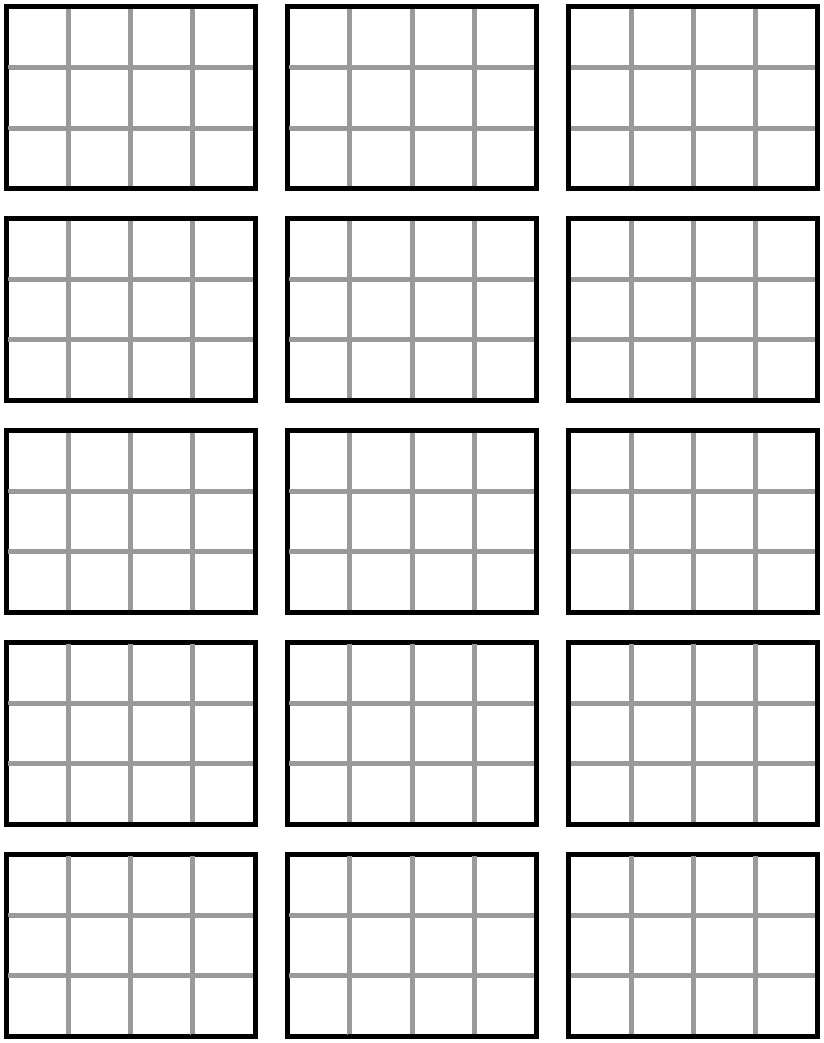

Determine all possible ways of cutting a 3×4 piece of paper into two figures each consisting of 6 of the 12 squares. The figures must be connected. They may be the same or different.

ANSWER: _____

TEAM CONTEST

Team : _____ *Score* : _____

10. A building has six floors and two elevators which always moving up and down independently. A person on the floor just below the top floor is waiting for an elevator. What is the probability that the first elevator to arrive is coming from above?

ANSWER: _____